Home Learning Year 6- *WB: 7th November 2020*

English		How long to spend
Spelling/Phonics:	**We are looking at words this week that end in –cious and -tious** **Please practice these spellings, you can use pyramid words, Look cover, check, draw pictures around the words or clap the syllables. Just like we would do in school.** **Monday- Fiction, Fictitious** **Tuesday- Vice, Vicious** **Wednesday- Caution, Cautious** **Thursday- Malice, Malicious** There are lots of fantastic videos to help with spelling on this Youtube Channel https://www.youtube.com/channel/UCywhh5mhHMqsf5deT1nJ1uA	*10 minutes a day*
Reading:	*Reminder about daily reading at home, reading your AR book.* *Please log in to Myon and complete your daily reading, when you have finished your book do not forget to do the accelerated learning quiz!* *Read the text 'Visiting Day' in your CGP book and complete pages 16, 17, 18 and 19*	*20 minutes a day*
Writing:	***Monday- Read through the balanced argument (WAGOLL) and identify key features such as vocabulary, main points, backing up opinion, formality.*** ***Tuesday- Read the WAGOLL again and plan 3 points as to why Turkeys should be banned at Christmas time, thinking about how you are going to explain why.*** ***Wednesday- Write a balanced argument*** ***Thursday- Edit your debate, thinking about those 'quick fixes'*** ***Friday- Read through the letter WAGOLL and write a formal letter*** ***to the farmer to persuade him to ban turkeys at Christmas.*** ***Please remember to practice your handwriting everyday too.***	*20 minutes a day*
Maths:		
Maths Warm Up	Fluent in five Monday 35, Tuesday 56, Wednesday 135, Thursday 103 and Friday 456 Double it /Half it +10 –10 X10, 100 and 1000, Divide by 10, 100, 100 Squared 2 Factors and 5 multiples Challenge- round it/divide it	10 minutes

Maths	Monday- To find missing angles around a point Angles around a point add up to 360 degrees. Opposite angles are the same Tuesday – To find missing angles in triangles Angles in a triangle add up to 180 degrees Equilateral triangles – all angles are the same Isosceles – Two angles are the same Scalene – All angles are different Wednesday – To find missing angles in quadrilaterals Angles in a quadrilateral add up to 360 degrees Thursday – To calculate angles – word problems Friday- Please complete the arithmetic quiz, you have 20 minutes to complete it.	20 minutes a day
Curriculum		
Topic	*Research a famous person of the 20th Century – Freda Carlo, Winston Churchill, Salvador Dali, Elton John, Andy Wahol.* *Create a fact file thinking about the following:* • *Birth* • *Childhood* • *Education* • *Job* • *Why they became famous* • *Struggles they faced*	Two after-noons

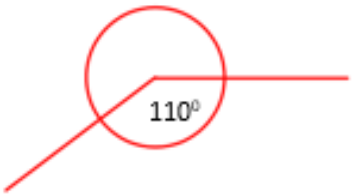
110⁰

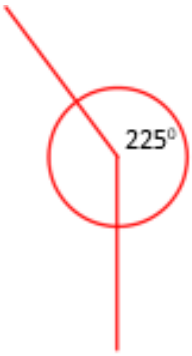
225⁰

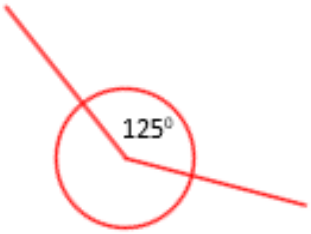
125⁰

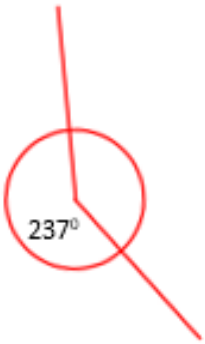
237⁰

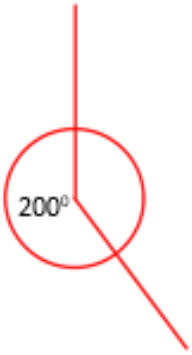
200⁰

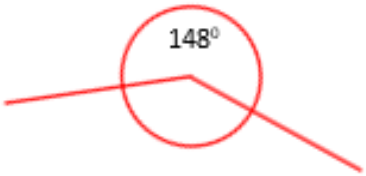
148⁰

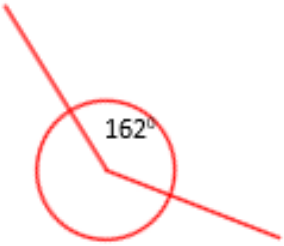
162⁰

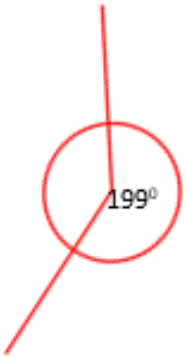
199⁰

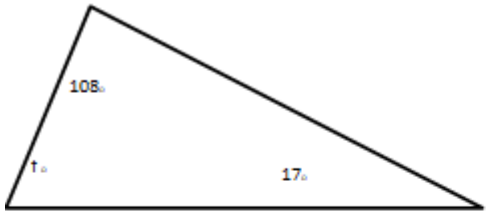

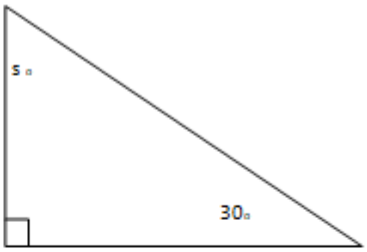

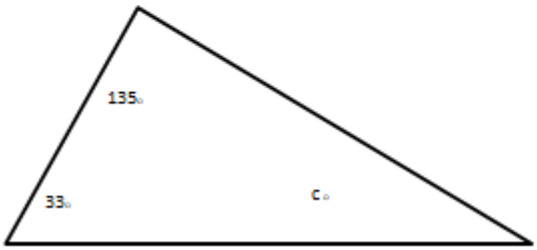

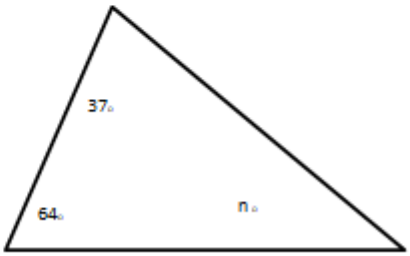

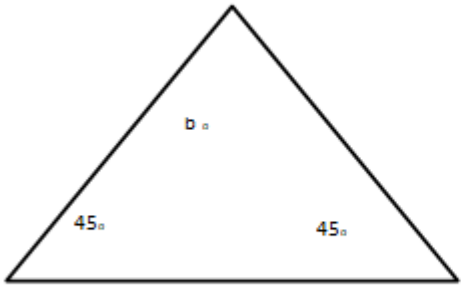

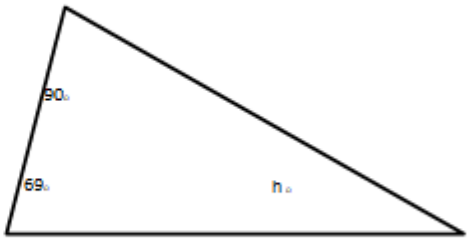

To find angles in a triangle

To find angles in quadrilaterals

1. Work out the value of the missing angles.

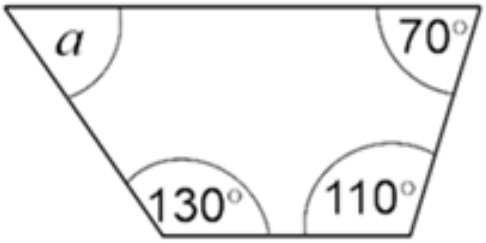

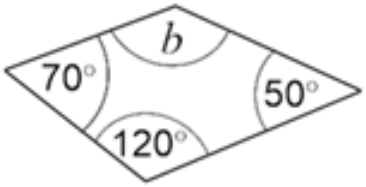

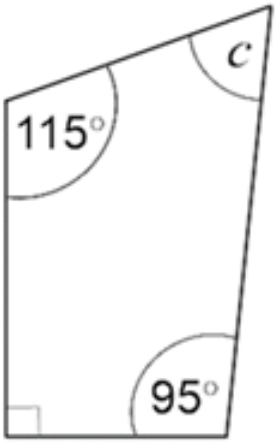

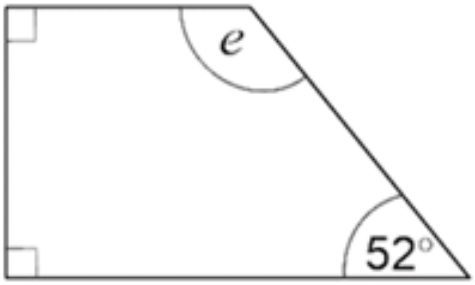

Work out the value of the missing angles **giving reasons** for each of your answers.

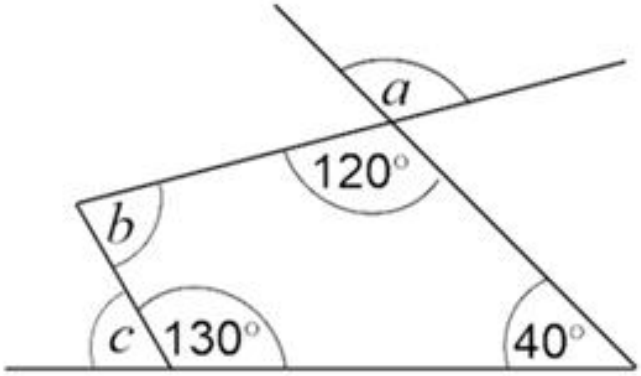

Q1.

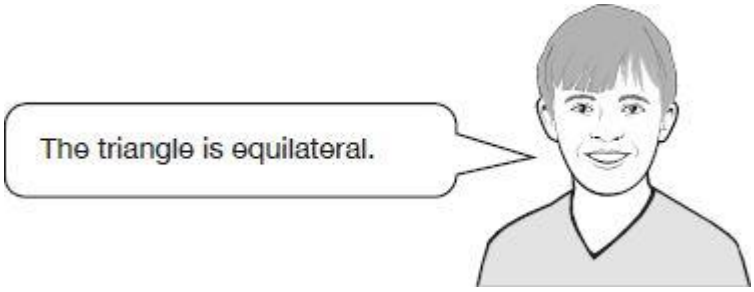

Two of the angles in a triangle are 70° and 40°

Jack says,

Explain why Jack is **not** correct.

1 mark

Q2.

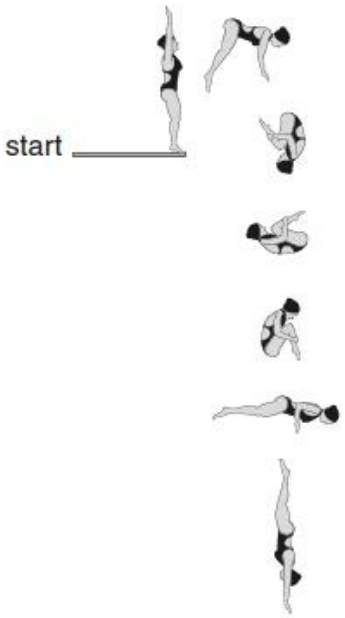

Layla completes one-and-a-half somersaults in a dive.

How many **degrees** does Layla turn through in her dive?

°

1 mark

Q3.

Anna has four **different** triangles.

Complete the table to show the size of the angles in each triangle.

Type of triangle	Angle 1	Angle 2	Angle 3
Isosceles	90°		
Right-angled	80°		
Isosceles	70°		
Isosceles	70°		

2 marks

Q4.

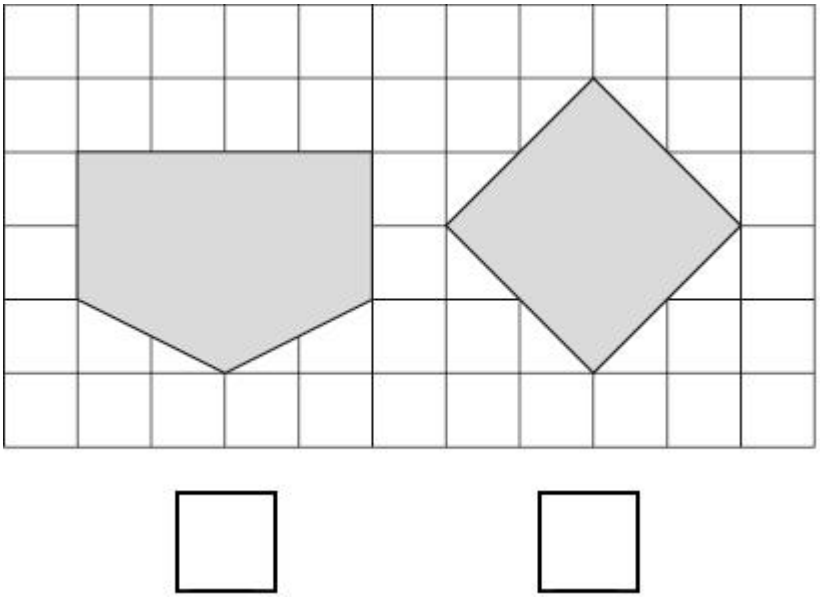

Here are two shapes on a square grid.

For each shape, write how many **right angles** it has.

1 mark

Q5.

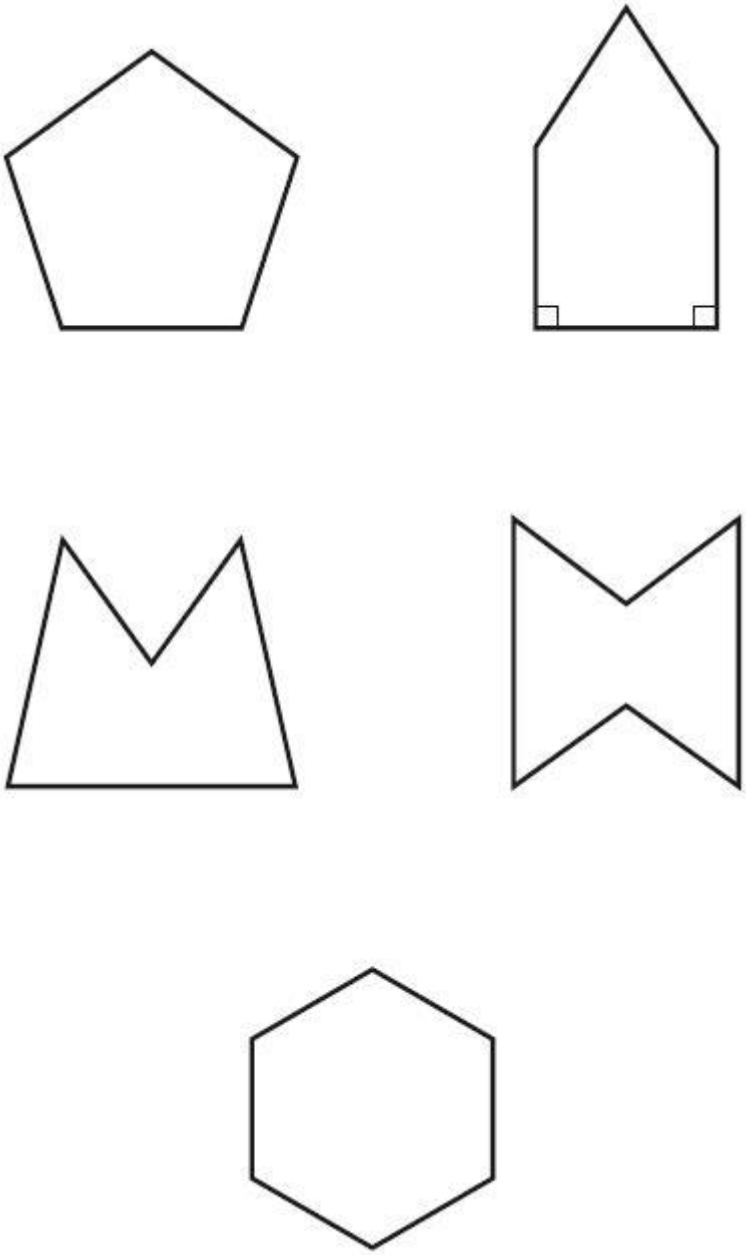

Circle the **pentagon** with exactly **four acute angles.**

1 mark

Q6.

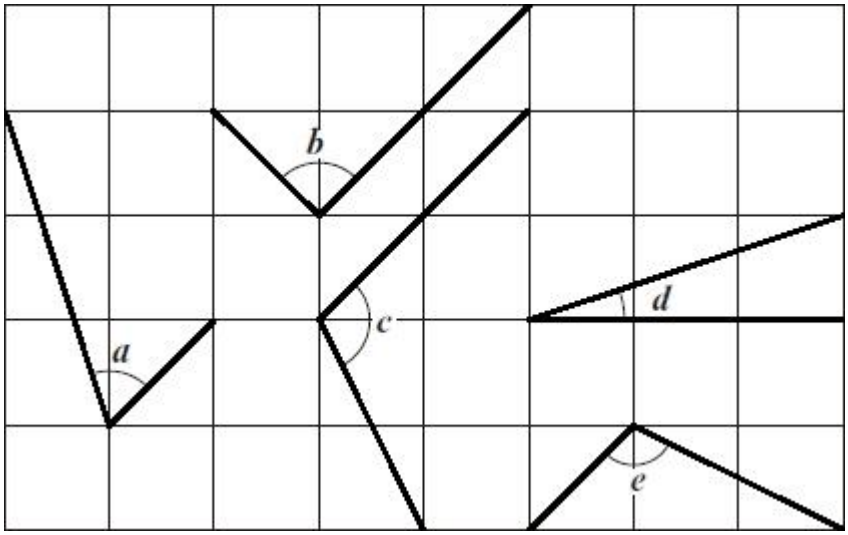

Here are five angles marked on a grid of squares.

Write the letters of the angles that are **obtuse**.

_____

1 mark

Write the letters of the angles that are **acute**.

_____

1 mark

Q7.

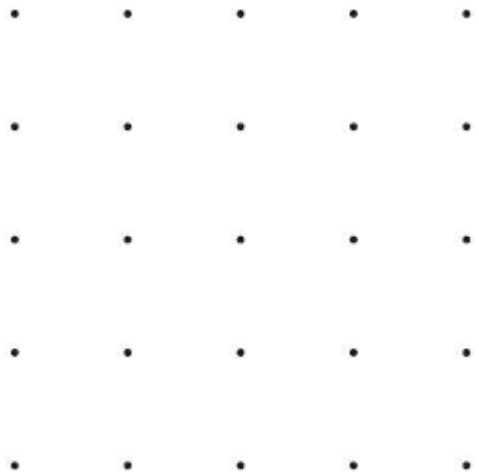

Join dots on the grid to make a quadrilateral that has **3 acute** angles.

1 mark

Q8.

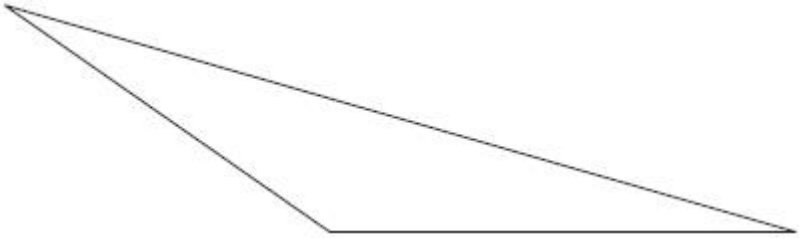

Here is a triangle.

Measure the shortest side accurately, in centimetres.

cm

1 mark

Measure the largest angle.

°

1 ma

Balanced Argument WAGOLL

Should we ban Christmas Traditions?

Christmas is known to many as being an extremely important time of the year; a time where family spend quality time together and celebrate. Christmas traditions are what makes this event a special time. Turkey for dinner (not forgetting the Brussel sprouts), presents under the tree, leaving carrots out for Rudolph to mention a few. Having said this, there are some animals that would say that because of one tradition in particular, it is not a 'special' time of the year, it is a disastrous time that causes hurt and anger within their family. There are clear arguments for and against this tradition and this balanced argument will examine the opinions for both sides.

Some animals on Pear Tree Farm would say that the notion of eating turkey for Christmas is ludicrous - which is why this celebration should be cancelled. One of the main reasons for this is that members of the turkey family are being segregated and punished. Turkeys, although they are delicious, are still living creatures who deserve to enjoy their life to the full, just like all of the other animals. Every year, Turkeys are being hounded. They want peace and quiet for once. They want their family to feel at rest as soon as December comes around. Some argue that nut roast dinners should be the new tradition for all to enjoy. They question why it always has to be the same meat every single year or even why it has to be meat at all! Nut roast is just as enjoyable and no one will suffer by putting this meal on the plate.

On the other hand, there are some farm animals who strongly encourage the tradition to stay the same as they feel that this time of year would not be the same otherwise. Enjoyed by all, Turkey is the meat that everyone wants to eat in December time. It is the meat that is being over sold in most restaurants and supermarkets due to its popularity. Everyone is desperate for it to be on their shiny platter in the middle of their decorated table on December 25th. Some also say that Turkeys are a 'Christmas bird' and therefore need to still be used in the right way at this time of year.

Having considered both sides of the argument, there are several reasons as to why turkeys should and should not be allowed to be involved with the Christmas traditions. There are many points (for and against) that have been put forward which all seem to form a strong argument. So, should Christmas be banned to stop the harm of the turkeys or should the tradition carry on for many more years to come?

How to structure your argument

Beginning - Title **Question ?** -Introduce the argument **For and against** -Background information **Christmas traditions etc**
Paragraph 2 -Argument for **Some people agree that….** -Reason why **As a consequence …** -evidence **Research suggests ...**
Paragraph 3 -Argument against **On the other hand..** -reason why **Subsequently ...** -evidence **A recent study showed…**
Conclusion -sum up your main ideas **Having considered both sides...** -personal judgement **Overall I believe…** -end point **End with a Question ?**

Letter WAGOLL for Friday's big write

To Farmer

This Christmas would you not consider forgoing the deceased bird? In today's farming system, beautiful, inquisitive, intelligent turkeys endure lives of suffering and painful deaths. Bellow you will find reasons to carve out a new tradition by flocking to vegan entrées-and thankfully, none of them require stuffing anyone.

First of all, you must considered that Turkeys are "smart animals with personality and character, and keen awareness of their surroundings," says Oregon State University poultry scientist Tom Savage. Research has shown that when an individual turkey is removed from his flock, even in domesticity, he will squawk in obvious protest until reunited with his posse. Astonishingly, they relish having their feathers stroked and will even dance when reunited with a person they recognise. Anyone who spends time with them at farm sanctuaries quickly learns that turkeys are as varied in personality as dogs and cats.

Another positive reason why you should not eat Turkeys for and opt for alternative comes from a study in the Nutrition Reviews journal which reports that "a low-fat vegan diet leads to weight loss of about 1 pound per week, even without additional exercise or limits on portion sizes, calories, or carbohydrates." Dr Neal Barnard (one of the studies authors) highlights the evidence that a vegan diet causes an increased calorie burn after meals, meaning plant-based foods are being used more efficiently as fuel for the body, as opposed to being stored as fat. Take the cruelty off your plate and look great? Sounds like a win-win situation.

Therefore, give up the giblets and carve out a new tradition this Christmas.. We suggest cooking a Tofurky Roast, a savory soy- and wheat-based roast with stuffing and gravy, or one of the plethora of roasts and "meat-free" loaves that Field Roast has to offer.

Finally, I hope you considered the points I have made and think carefully about your choice in Christmas dinner; give animals and yourself something to be really merry about this year. We wish you a merry Christmas and a happy new year.

Yours sincerely

Mathew Turkey